Star Grid Game

I can perform mental calculations with mixed operations.

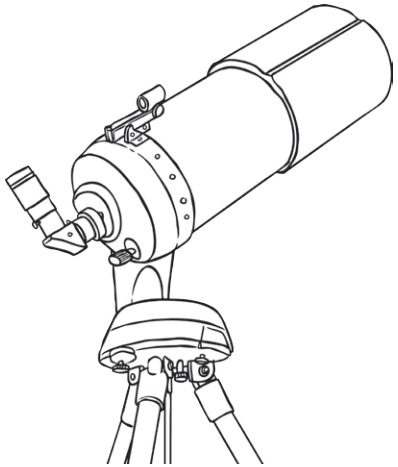

Hide your three stars on this grid in different coordinate squares.

4				
3				
2				
1				
	1	2	3	4

Use this grid to help you find your partner's stars.

4				
3				
2				
1				
	1	2	3	4

REGENT STUDIES
Focused education on life's walk!
www.regentstudies.com

Star Grid Game

I can perform mental calculations with mixed operations.

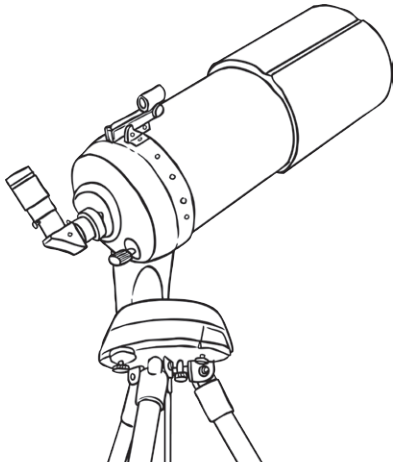

Hide your three stars on this grid in different coordinate squares.

4				
3				
2				
1				
	1	2	3	4

Use this grid to help you find your partner's stars.

4				
3				
2				
1				
	1	2	3	4

REGENT STUDIES
Focused education on life's walk!
www.regentstudies.com

Player One Card

Choose a question from your pack to complete. Once completed, your partner will check the answer using the answer sheet included in their pack. If your answer is correct, you may choose a coordinate to find your partner's hidden stars. Repeat again with your partner. You have your partner's answer sheet included in your pack to check their answers. The first person to find all their partner's hidden stars wins!

You can use a whiteboard or a piece of paper to jot key numbers.

1) 310.55 + 2459 + 259.46	2) 254.7 ÷ 10 +359.09	3) 32.4 × 4 - 18.17	4) 55.3 × 4 + 334.43
5) 2700 ÷ 3 × 40	6) 315 ÷ 15 × 2.5	7) 83.4 × 8 - 450	8) 48.15 × 10 + 40.81
9) 175.5 ÷ 5 × 1000	10) 3.51 + 9.38 + 1.04	11) 104.5 - 50 - 0.45	12) 8.99 + 76.4 + 25.0
13) 15 × 3.5 + 7.05	14) 11.4 × 8 - 54.5	15) 90 ÷ 4 + 4.003	16) 56.5 + 382.4 - 101.5

Player 2's answers

1) 35 000
2) 13.93
3) 54.05
4) 110.39
5) 59.55
6) 36.7
7) 26.503
8) 337.4
9) 3029.01
10) 384.56
11) 111.43
12) 555.63
13) 36 000
14) 52.5
15) 217.2
16) 522.31

REGENT STUDIES
Focused education on life's walk!
www.regentstudies.com

Player Two Card

Choose a question from your pack to complete. Once completed, your partner will check the answer using the answer sheet included in their pack. If your answer is correct, you may choose a coordinate to find your partner's hidden stars. Repeat again with your partner. You have your partner's answer sheet included in your pack to check their answers. The first person to find all their partner's hidden stars wins!

You can use a whiteboard or a piece of paper to jot key numbers.

1) 175.5 ÷ 5 × 1000	2) 3.51 + 9.38 + 1.04	3) 104.5 - 50 - 0.45	4) 8.99 + 76.4 + 25.0
5) 15 × 3.5 + 7.05	6) 11.4 × 8 - 54.5	7) 90 ÷ 4 + 4.003	8) 56.5 + 382.4 - 101.5
9) 310.55 + 2459 + 259.46	10) 254.7 ÷ 10 + 359.09	11) 32.4 × 4 - 18.17	12) 55.3 × 4 + 334.43
13) 2700 ÷ 3 × 40	14) 315 ÷ 15 × 2.5	15) 83.4 × 8 - 450	16) 48.15 × 10 + 40.81

Player 1's answers

1) 3029.01
2) 384.56
3) 111.43
4) 555.63
5) 36 000
6) 52.5
7) 217.2
8) 522.31
9) 35 100
10) 13.93
11) 54.05
12) 110.39
13) 59.55
14) 36.7
15) 26.503
16) 337.4